NAME _____ DATE _____

Unifix Train Fact Families page 1 of 2

1 Write a fact family to match each Unifix train below. Include 2 addition and 2 subtraction sentences.

Unifix Train	Fact Family
example 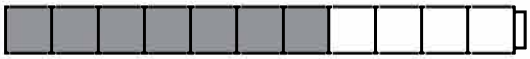	7 + 4 = 11 4 + 7 = 11 11 − 7 = 4 11 − 4 = 7
a 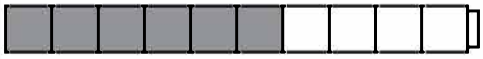	
b 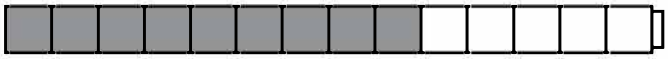	
c 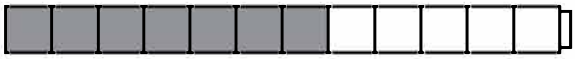	
d 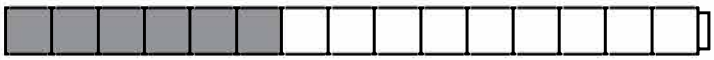	

NAME _____ DATE _____

Unifix Train Fact Families page 2 of 2

2 Color in each train below. Use 2 colors and color in every cube. Write a fact family for each train.

Unifix Train	Fact Family
a 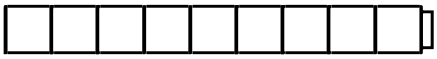	
b 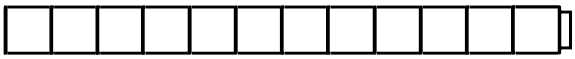	
c 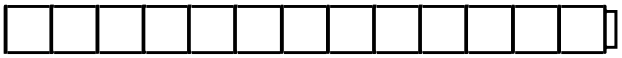	
d 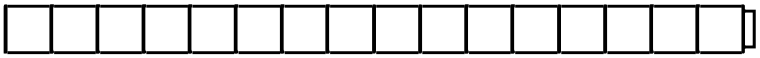	